ಒಟ್ಟು ಮುದ್ರಿತ ಪುಟಗಳ ಸಂಖ್ಯೆ : 12]

Total No. of Printed Pages : 12]

ಒಟ್ಟು ಪ್ರಶ್ನೆಗಳ ಸಂಖ್ಯೆ : 38]

Total No. of Questions : 38]

ಸಂಕೇತ ಸಂಖ್ಯೆ : 85-E

Code No. : 85-E

A

CCE RR

Question Paper Serial No. 600

ವಿಷಯ : ಸಮಾಜ ವಿಜ್ಞಾನ

Subject : SOCIAL SCIENCE

(ಇಂಗ್ಲಿಷ್ ಮಾಧ್ಯಮ / English Medium)

(ಪುನರಾವರ್ತಿತ ಶಾಲಾ ಅಭ್ಯರ್ಥಿ / Regular Repeater)

ದಿನಾಂಕ : 30. 06. 2022] [Date : 30. 06. 2022

ಸಮಯ : ಬೆಳಗ್ಗೆ 10-30 ರಿಂದ ಮಧ್ಯಾಹ–1-45 ರವರೆಗೆ] [Time : 10-30 A.M. to 1-45 P.M.

ಗರಿಷ್ಠ ಅಂಕಗಳು : 80] [Max. Marks : 80

General Instructions to the Candidate :

1. This question paper consists of objective and subjective types of 38 questions.
2. This question paper has been sealed by reverse jacket. You have to cut on the right side to open the paper at the time of commencement of the examination. Check whether all the pages of the question paper are intact.
3. Follow the instructions given against both the objective and subjective types of questions.
4. Figures in the right hand margin indicate maximum marks for the questions.
5. The maximum time to answer the paper is given at the top of the question paper. It includes 15 minutes for reading the question paper.

TEAR HERE TO OPEN THE QUESTION PAPER

ಇಲ್ಲಿ ಕತ್ತರಿಸಿರಿ–ಪ್ರಶ್ನೆಪತ್ರಿಕೆಯನ್ನು ತೆರೆಯಲು ಇಲ್ಲಿ ಕತ್ತರಿಸಿರಿ

Tear here

I. ***Four*** **choices are given for each of the following questions / incomplete statements. Choose the correct answer and write the complete answer along with its letter of alphabet.** **8 × 1 = 8**

1. The one who became the Peshwa after the First Anglo-Maratha War was

   (A) Narayana Rao

   (B) Madhav Rao II

   (C) Nana Phadnavis

   (D) Raghunath Rao.

2. The Drain Theory was explained by

   (A) Dadabhai Naoroji

   (B) Mahatma Gandhi

   (C) A. O. Hume

   (D) Bal Gangadhar Tilak.

3. The country that adopted Non-Aligned Policy in its Foreign policy is

(A) America

(B) Russia

(C) China

(D) India.

4. Annamalai Wild Life Sanctuary is in the state of

(A) Karnataka

(B) Kerala

(C) Tamil Nadu

(D) Telangana.

5. The value of goods and services produced in a country in one year is called as

(A) Per capita income

(B) Development

(C) National Income

(D) Human Development Index.

6. In India, the Consumer Protection Act came into force in the year

(A) 1962

(B) 1968

(C) 1976

(D) 1986.

7. An important women movement is

(A) Alcohol prohibition movement

(B) Untouchability prevention movement

(C) Labour movement

(D) Farmer's movement.

8. The best example for labour without pay is

(A) Road side business

(B) Painting for self satisfaction

(C) Working in industries

(D) Working in schools as teachers.

II. Answer the following questions in a sentence each : 8 × 1 = 8

9. Why is March 15, 1962 an important day in the history of World Consumers' movement ?

10. Why are the Tropical Deciduous Forests known as 'Monsoon Forests' ?

11. What was the important effect of Chipko Movement ?

12. What is the reason for high temperature in India during summer season ?

13. Who implemented the Subsidiary Alliance ?

14. Which treaty ended the II Anglo-Mysore War ?

15. Which neighbouring country invaded India in 1962 ?

16. Who said that "The true development of India is the development of its villages" ?

III. Answer the following questions in *two* to *four* sentences / points each : **8 × 2 = 16**

17. Mention the results of the Battle of Buxar.

18. How was Goa liberated from the Portuguese in 1961 ?

19. Which factors have influenced on the Foreign policy of India ?

OR

What were the major problems that emerged after World War II ?

20. List out the challenges faced by unorganized sector workers.

OR

List out the important Environmental movements.

21. Which are the main physiographic divisions of India ?

22. What are the causes for soil erosion ?

23. Mention the objectives of economic development.

24. Which are the types of Bank Account ?

IV. Answer the following questions in *six* sentences / points each :

9 × 3 = 27

25. How did the British Education impact on Indians ?

OR

How did Sangoli Rayanna fight against the British ?

26. What are the aims of Arya Samaj ?

27. 'The revolt of 1857 failed due to various reasons.' Explain.

28. Explain India's relationship with Russia.

29. What are the measures taken by independent India to eradicate untouchability ?

30. What are the factors that influence the localization of industries ?

OR

Explain the importance of transport in the development of a country.

31. What are the effects of floods ?

32. What are the causes for the changes in the supply of factors of production ?

OR

What are the key features of the Panchayat Raj System ?

33. Mention the functions of bank.

OR

Mention the characteristics of an entrepreneur.

V. Answer the following questions in about *eight* sentences / points each : **4 × 4 = 16**

34. Explain the role of Subhash Chandra Bose in Indian National struggle.

35. Explain the various tribal revolts in Indian independence struggle.

OR

Explain the role of Radicals in Indian National Movement.

36. What are the measures taken by the government to improve the status of women ?

37. List out the various types of agriculture practised in India.

VI. 38. Draw an outline map of India and mark the following : 1 + 4 = 5

a) $82\frac{1}{2}^{\circ}$ E. Longitude

b) River Narmada

c) New Mangaluru Port

d) Bhakra-Nangal project.

Alternative Question for Visually impaired Candidates only :

(In lieu of Q. No. 38) **5**

Mention the main aims of the Multipurpose River Valley projects.